Thursday's Numeracy – naming 3D shapes

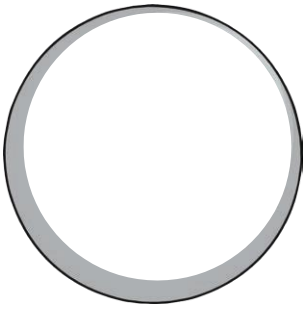

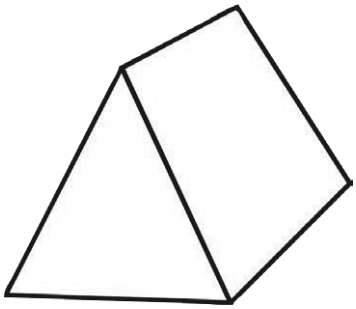

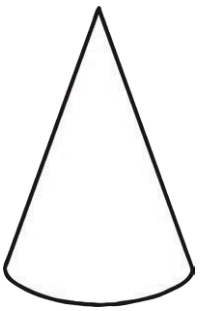

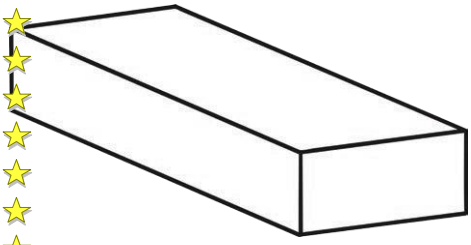

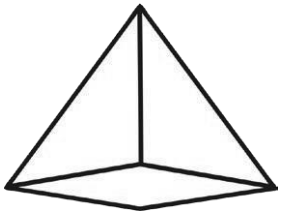

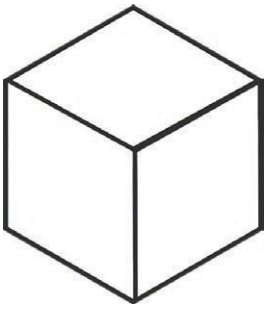

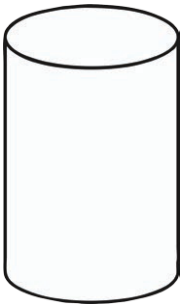

Square Based Pyramid		**Cube**
Cone	**Cylinder**	**Cuboid**
Triangular Prism		**Sphere**

Now have a hunt around your house. Can you find, draw and label object that each of these shapes?

Sphere	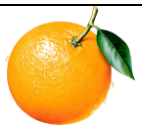	Triangular prism	
Cylinder		Cuboid	
Cone		Square based pyramid	
Pyramid			